1 A pack of paper has 150 sheets.

4 children each take 7 sheets.

How many sheets of paper are left in the packet?

Show your method

2 marks

2 Here are six digit cards.

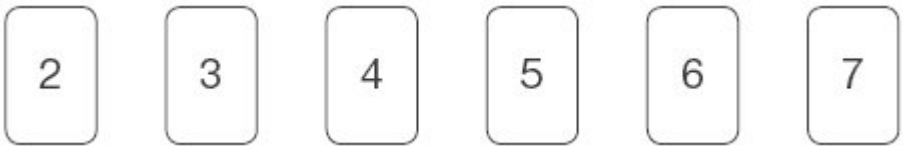

Use **all six** digit cards to make three multiples of 3

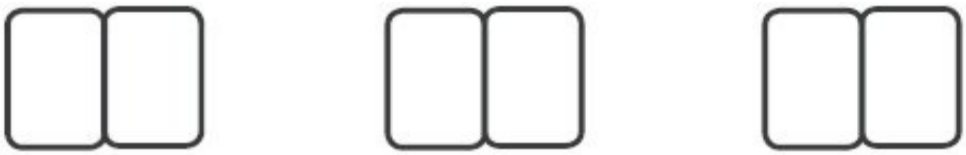

1 mark

3

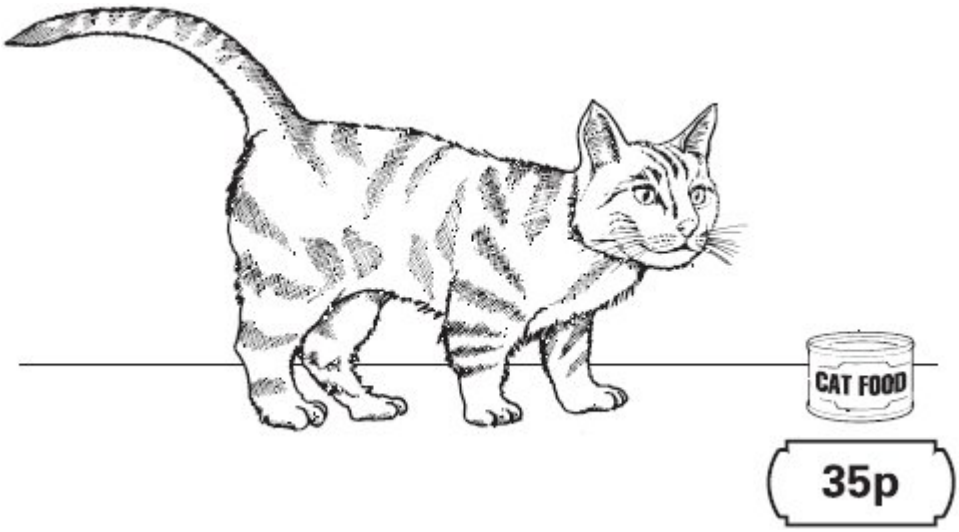

Sarah's cat eats one tin of this cat food each day.

How much does it cost to feed Sarah's cat for **7** days?

Show your method

£

2 marks

4 Circle all the **multiples of 8** in this list of numbers.

18 32 56 68 72

1 mark

5 Write in what the **missing** numbers could be.

100 – ☐ – ☐ = 55

1 mark

Write in the **missing** number.

$$30 \times \square = 120$$

1 mark