1

The numbers in this sequence increase by 14 each time.

Write the missing numbers.

[ ] 82 96 [ ] 124 138 [ ]

2 marks

2

The sum of two numbers is 100

Write in the missing digits.

3 [ ] + [ ] 3 = 1 0 0

1 mark

3

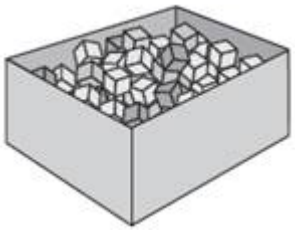

Seb has a box of **120** cubes.

He uses some of the cubes to build a tower.

77 cubes are left over.

How many cubes has he used?

[ ]

1 mark

Seb has **77** cubes left over.

He builds two more towers.

One tower uses **18** cubes and the other uses **35** cubes.

How many of his **77** cubes has he got left now?

Show your method

2 marks

4

Megan has 7 coins that make one pound.

The coins are of **only two** different kinds.

What are the 7 coins?

1 mark

5

In these calculations, each missing sign is a **+** or a **–**

Write the missing signs in the circles.

8 ◯ 7 ◯ 6 ◯ 5 = 2

1 mark

8 ◯ 7 ◯ 6 ◯ 5 = 4

1 mark