1 John buys one toy car and one pack of stickers.

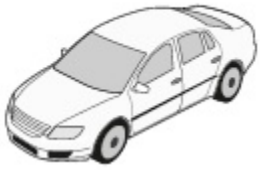

£1.49

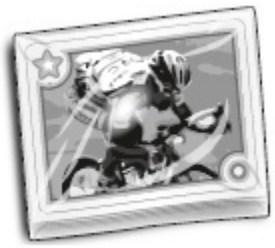

£1.64

He pays with a **£10** note.

How much change does John get?

Show your method

£

2 marks

2

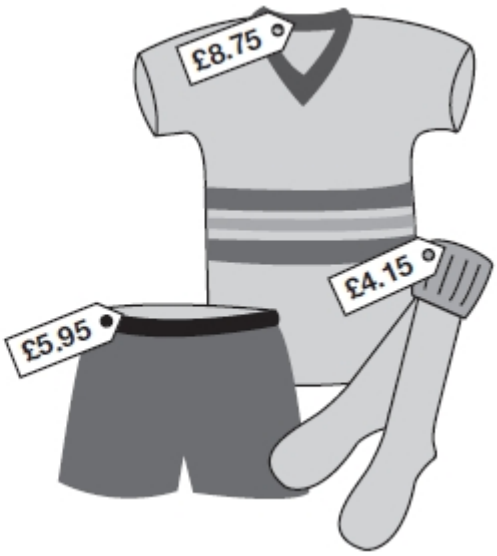

The table shows the cost of a new football kit.

Item	Cost
Shirt	£8.75
Shorts (1 pair)	£5.95
Socks (1 pair)	£4.15

Altogether, how much does the complete football kit cost?

£

1 mark

3 The children at Farmfield School are collecting money for charity.

Their target is to collect £360

So far they have collected £57.73

How much **more** money do they need to reach their target?

£

1 mark

4

6 pencils cost **£1.68**

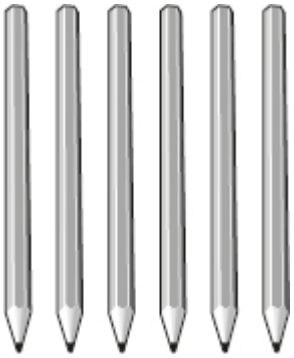

3 pencils and 1 rubber cost **£1.09**

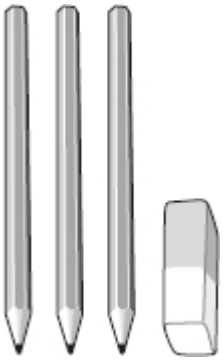

What is the cost of **1 rubber**?

Show your method

2 marks

5 These are some prices in a fish and chip shop.

Fish £2.30	Peas 35p
Sausage £1.80	Curry sauce 40p
Chips (small bag) 60p	Bread roll 30p
Chips (large bag) 90p	Pickled onion 28p

Alfie buys one fish, a large bag of chips and a pickled onion.

How much does he pay?

£

1 mark

Megan buys a sausage and a bread roll.

Chen buys a small bag of chips and a curry sauce.

How much **more** does Megan pay than Chen?

Show your method

£

2 marks