1 Write the missing numbers.

4000 → is one thousand **less** than → ☐

2000 → is one hundred **more** than → ☐

1 mark

2

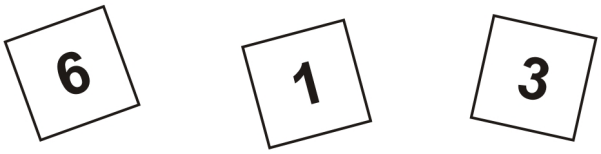

Here are three digits.

Use **all** the digits **6**, **1** and **3** to write a number that is **between 100** and **140**

☐☐☐

1 mark

Use **all** the digits **6**, **1** and **3** to complete this **subtraction**.

☐☐ – ☐ = 25

1 mark

3

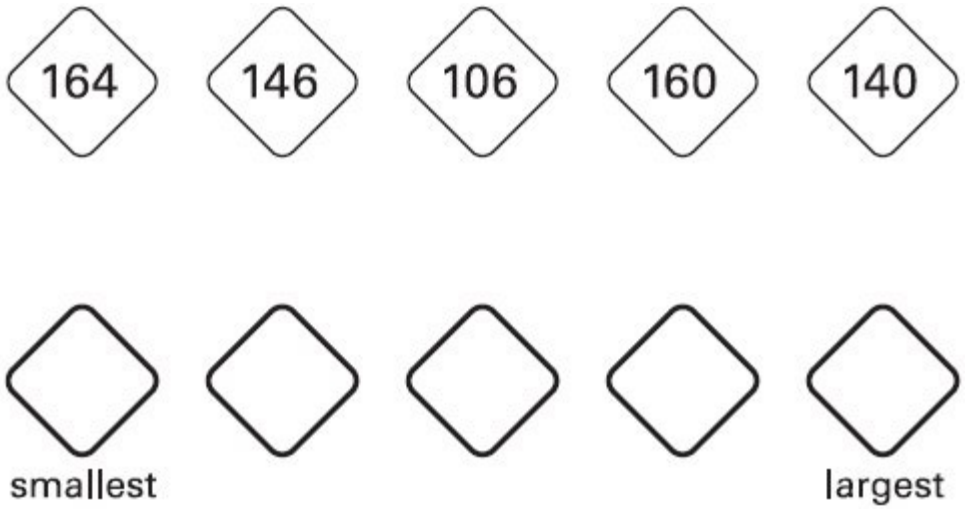

Write these numbers in order.

1 mark

4

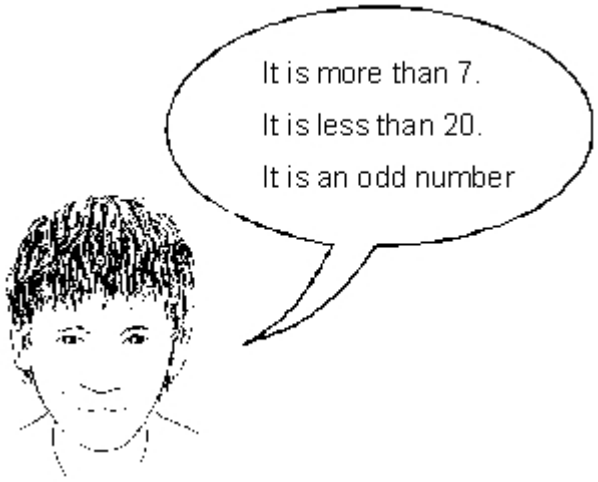

Write one number Dinesh might be thinking of.

1 mark

5 Ben had 92 cards.

Sam gave him 10 more.

Flo gave him 100 more.

How many cards does Ben have now?

cards

1 mark